Concurrent Algorithms November 10, 2020

Exercise 7

Problem 1.

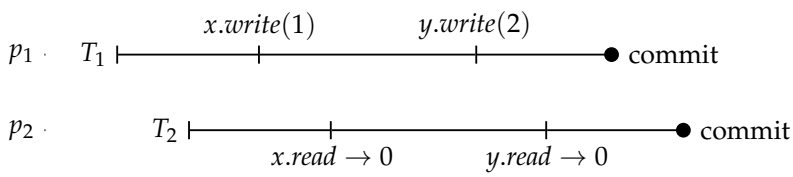

Figure 1: Transactional execution 1.

Each of the following executions represents an interleaving of transactions executed by a Transactional Memory object. For each execution:

- Specify whether it is *opaque* or not.
- If it is not, suggest a modification to make it *opaque*.
- Specify an equivalent sequential execution of transactions.

Reminder: An execution is *opaque* if it is equivalent to some sequential execution in which every transaction, even aborted, observes a consistent state of the memory. A transaction in a sequential execution observes a consistent state of the memory if for every transactional variable x every read operation on x within the transaction returns the value written by the last successful write operation on x or the initial value if there are no write operations on x.

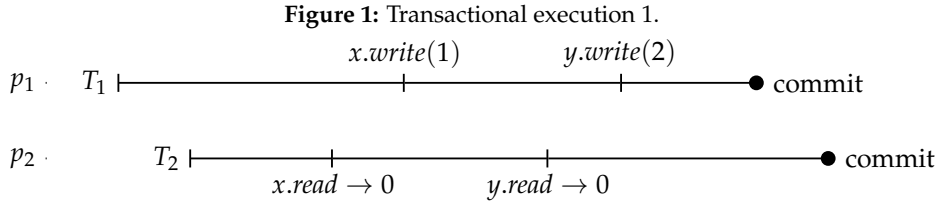

Figure 2: Transactional execution 2.

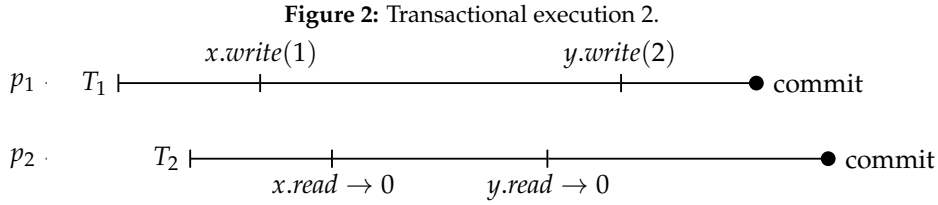

Figure 3: Transactional execution 3.

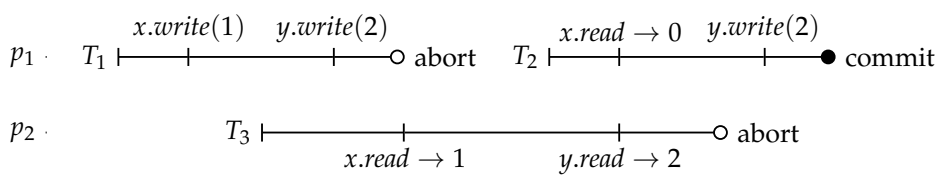

Figure 4: Transactional execution 4.

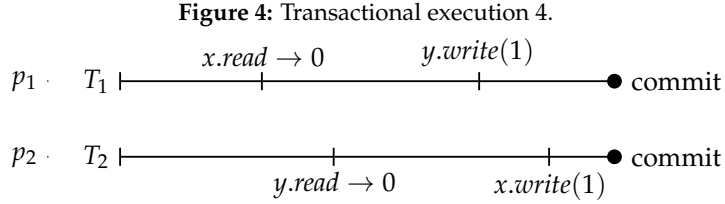

Figure 5: Transactional execution 5.

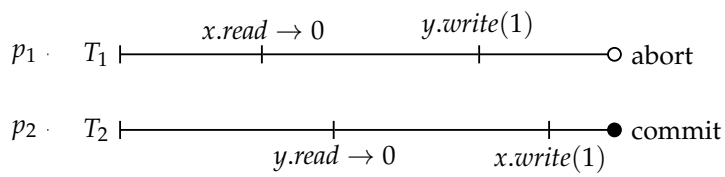

Figure 6: Transactional execution 6.

Problem 2.

Implement following objects using transactional memory:

- A snapshot.
- A strong counter.
- A compare-and-swap that works on several locations in an array. It takes the indices of the locations, expected old values and the new values as parameters. Only if all the locations in the array have the expected values, it swaps them with the new ones.